Name: _____

time to the Hour

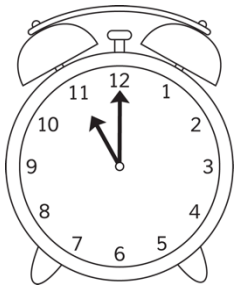

Read the analog clock and write the time in the digital clock.

:

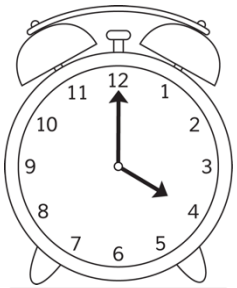

:

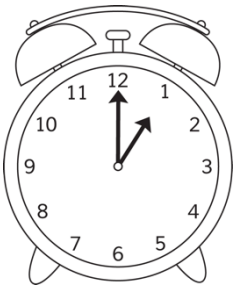

:

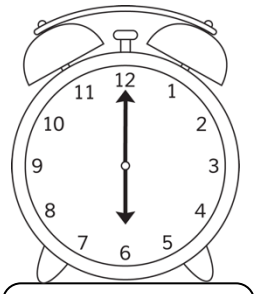

:

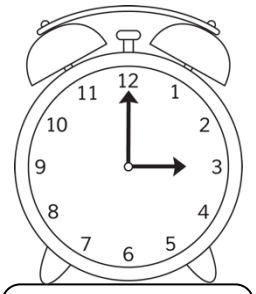

:

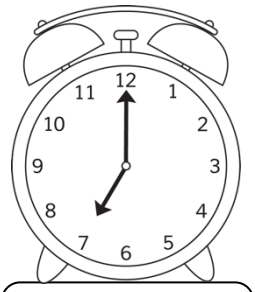

:

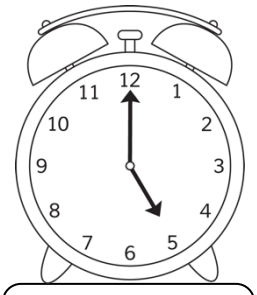

:

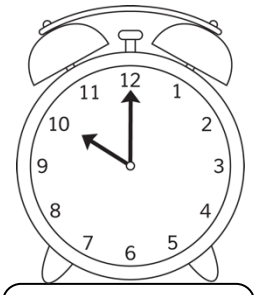

:

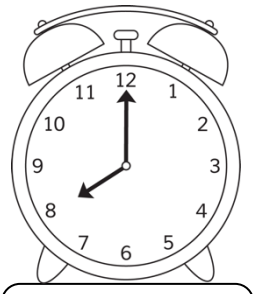

:

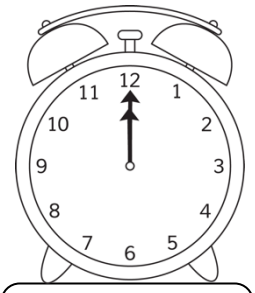

:

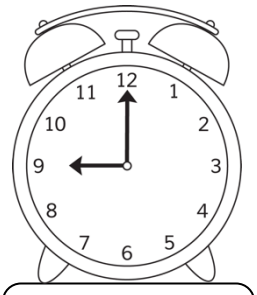

:

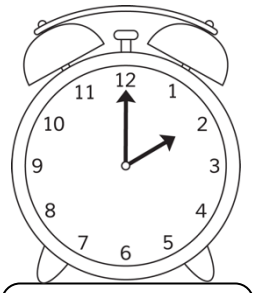

:

Antoinette Wright ~ 2014