Telling time - half hours

Grade 2 Time Worksheet

Write the time below each clock.

1.

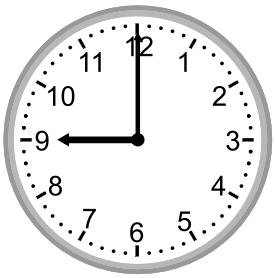

9:00

2.

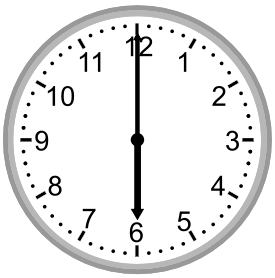

6:00

3.

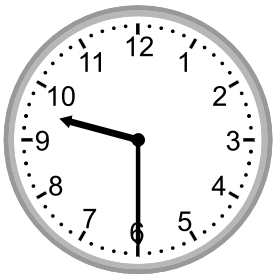

9:30

4.

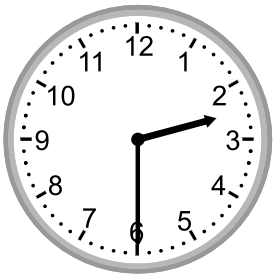

2:30

5.

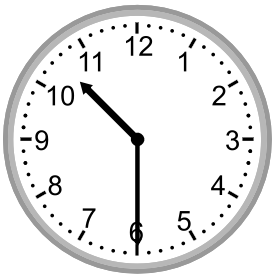

10:30

6.

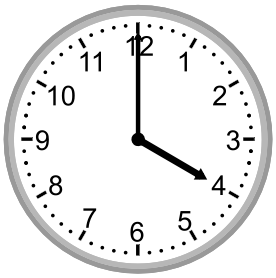

4:00

7.

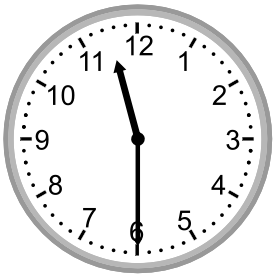

11:30

8.

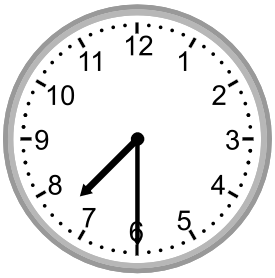

7:30

9.

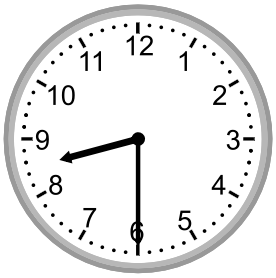

8:30

© www.k5learning.com