Identifying equal parts

Grade 1 Fractions Worksheet

Circle the 7 shapes that have been split into equal parts:

Triangles

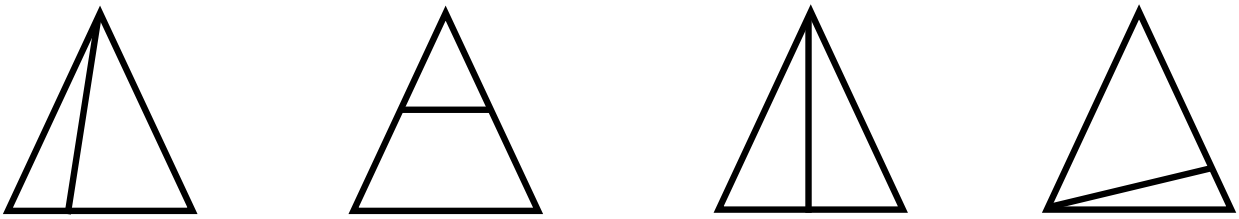

Squares

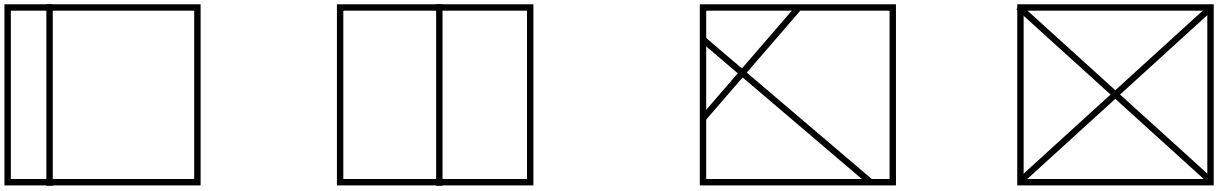

Circles

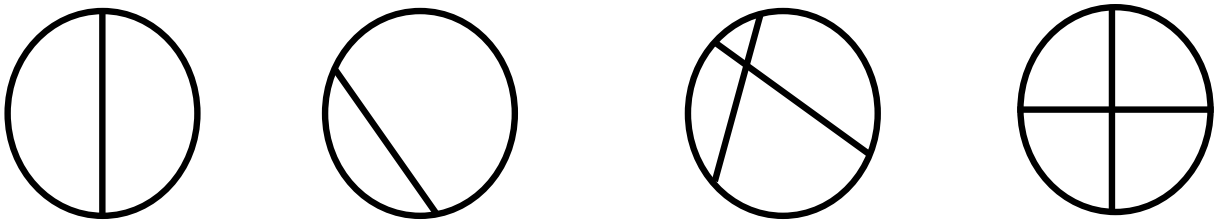

Rectangles

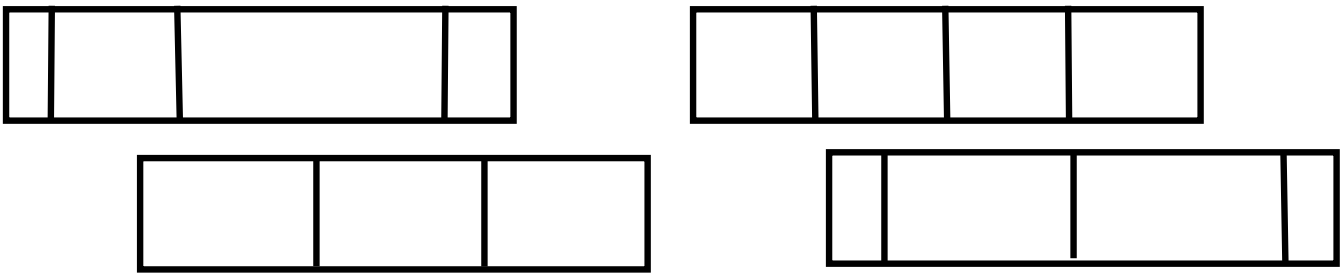

© www.k5learning.com