Identify numerators and denominators

Grade 2 Fractions Worksheet

Fill in the table.

Fraction		Numerator	Denominator
$\frac{1}{2}$			
$\frac{1}{3}$			
$\frac{1}{4}$			
$\frac{2}{5}$			
$\frac{5}{6}$			
$\frac{3}{8}$			
$\frac{2}{7}$			